4ono.com

Perfect solution to all problems

Tips, Tricks, General Knowledge, Current Affairs, Latest Sample, Previous Year, Practice Papers with solutions.

CBSE 10th Maths 2016 Unsolved Paper
Summative Assessment - I

Click Button Below To Buy Solution

BUY NOW WITH PayUmoney

Only ₹ 25

OR

Call us on ***9557655662*** for *Paytm* or *UPI / NEFT payment*

Note

This pdf file is downloaded from www.4ono.com. Editing the content or publicizing this on any blog or website without the written permission of Rewire Media is punishable, the suffering will be decided under DMCA

4ono.com 4ono.com 4ono.com 4ono.com 4ono.com 4ono.com 4ono.com 4ono.com 4ono.com 4ono.com 4ono.com 4ono.com 4ono.com

CBSE 10th Maths 2016 Unsolved Paper
Summative Assessment - I

TIME - 3HR. | QUESTIONS – 30

THE MARKS ARE MENTIONED ON EACH QUESTION

SECTION - A

Question 1: Which of the following numbers has terminating decimal expansion?

$(a).\ \frac{21}{2^3 5^6}$

$(b).\ \frac{17}{49}$

$(c).\ \frac{89}{2^2 3^2}$

$(d).\ \frac{37}{45}$

Question 2: If $\theta = 45°$, the value of $\operatorname{cosec}^2\theta$ *is*

$(a)\ \frac{1}{2}$

$(b)\ \ 1$

$(c)\ \frac{1}{2}$

$(d)\ \ 2$

Question 3: If $\sin(60° + \theta) - \cos(30° - \theta)$ *is equal to*

$(a)\ 2\cos\theta$

$(b)\ 2\sin\theta$

$(c)\ \ 1$

$(d)\ \ 0$

Download More @www.4ono.com

4ono.com 4ono.com 4ono.com 4ono.com 4ono.com 4ono.com 4ono.com 4ono.com 4ono.com 4ono.com 4ono.com 4ono.com 4ono.com

Question 4: The $[HCF \times LCM]$ for the number 50 and 20 is

(a) 10
(b) 1000
(c) 100
(d) 110

Question 5: The value of k for which the pair of linear equations

$$4x + 6y - 1 = 0 \; and \; 2x + ky - 7 = 0, represents \; parallel \; lines \; is$$

(a) $k = 3$
(b) $k = -3$
(c) 2
(d) -2

Question 6: The value of $[(\sec\theta + \tan\theta)(1 - \sin\theta)]$is equal to

(a) $\tan^2\theta$
(b) $\sin^2\theta$
(c) $\cos\theta$
(d) $\sin\theta$

Question 7: If $A = 45°$ and $B = 30°$, $then\ the\ value$ $\sin A \cos B + \cos A \sin B$ is

$(a)\dfrac{\sqrt{3}+1}{2\sqrt{2}}$

$(b)\dfrac{\sqrt{3}+1}{2\sqrt{3}}$

$(c)\dfrac{\sqrt{3}-1}{2\sqrt{2}}$

$(d)\dfrac{\sqrt{3}-1}{2\sqrt{3}}$

Download More @www.4ono.com

4ono.com 4ono.com 4ono.com 4ono.com 4ono.com 4ono.com 4ono.com 4ono.com 4ono.com 4ono.com 4ono.com 4ono.com 4ono.com

Question 8: If the pair of linear equations

$$3x + 2y = 1$$

$$(2k + 1)x + (k + 2)y = k - 1$$

Has infinitely many solution, then the value of k is

(a) 2
(b) 4
(c) 3
(d) 5

Question 9: If the HCF of 210 and 55 is expressible in the form $210 \times 5 + 55 \times p$, then the value of p is

(a) -17
(b) -18
(c) -20
(d) -19

Question 10:

The mean of first 20 natural numbers is

(a) 7.5
(b) 8.5
(c) 9.5
(d) 10.5

SECTION - B

Question 11:

If α and β are the zeroes of the quadratic polynomial $p(x) = x^2 - (k + 6)x + 2(2k - 1)$, then find the value of k, $if\ \alpha + \beta = \frac{1}{2}\alpha\beta$.

Question 12:

Find a quadratic polynomial with zeroes $3 + \sqrt{2}\ and\ 3 - \sqrt{2}$.

Download More @www.4ono.com

4ono.com 4ono.com 4ono.com 4ono.com 4ono.com 4ono.com 4ono.com 4ono.com 4ono.com 4ono.com 4ono.com 4ono.com 4ono.com

Question 13:

$If\ \cot\theta = \frac{7}{8}$, **Find the value of** $\frac{(1+\sin\theta)(1-\sin\theta)}{(1+\cos\theta)(1-\cos\theta)}$

Question 14:

Solve for x and y

$$\left.\begin{aligned}\frac{5}{x}+\frac{1}{y}&=2\\ \frac{6}{x}-\frac{3}{y}&=1\end{aligned}\right\}\ x\neq 0, y\neq 0$$

Question15:

$$\frac{\sqrt{\operatorname{cosec} A-1}}{\sqrt{\operatorname{cosec} A+1}}+\frac{\sqrt{\operatorname{cosec} A+1}}{\sqrt{\operatorname{cosec} A-1}}=2\sec A$$

OR

If ABC is a right angle triangle, right-angles at C. If $\angle A = 30°\ and\ AB = 50$ units, find the remaining two sides and $\angle B\ of\ \Delta ABC$.

Question 16:

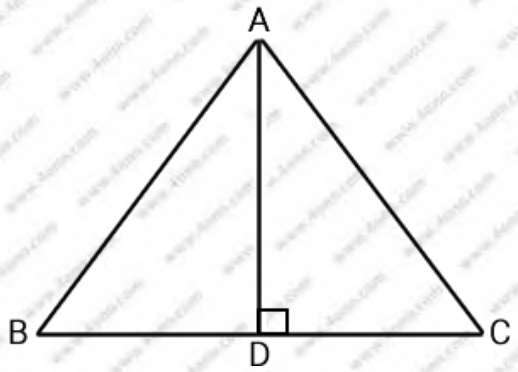

If ABC is an equilateral triangle with AD⊥ BC, then prove $AD^2 = 3DC^2$

Solution:

Download More @www.4ono.com

4ono.com 4ono.com 4ono.com 4ono.com 4ono.com 4ono.com 4ono.com 4ono.com 4ono.com 4ono.com 4ono.com 4ono.com 4ono.com

Question 17:

The length of 42 leaves of a plant are measure correct up to the nearest millimeter and the data is as under:

Length (in m)	118-126	126-134	134-142	142-150	150-158	158-166
Number of leaves	4	5	10	14	4	5

Find the mode length of the leaves.

Question 18:

A and B each have certain number of oranges. A says to B, "If you give me 10 of your oranges, I will have twice the number of oranges left with you". B replies, "If you give me 10 of your oranges, I will have the same number of oranges as left with you". Find the number of oranges with A and B separately.

SECTION - C

Question 19:

Prove that $\sqrt{5}$ is an irrational number

OR

Prove that $5 + 3\sqrt{2}$ is an irrational number

Question 20:

Prove that for any positive integer n, $n^3 - n$ is divisible by 6.

Question 21:

A two-digit number is obtained by either multiplying sum of the digits by 8 and adding 1 or by multiplying the difference of the digits by 13 and adding 2. Find the numbers.

Download More @www.4ono.com

4ono.com 4ono.com 4ono.com 4ono.com 4ono.com 4ono.com 4ono.com 4ono.com 4ono.com 4ono.com 4ono.com 4ono.com 4ono.com

Question 22:

If α and β are the zeroes of the quadratic polynomial $f(x) = x^2 - 1$,

find a quadratic polynomial whose zeroes are $\frac{2\alpha}{\beta}$ *and* $\frac{2\beta}{\alpha}$

Question 23:

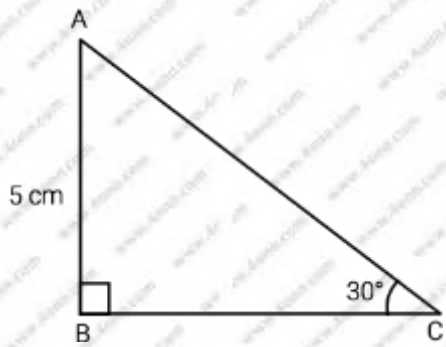

In figure, ABC is a triangle right-angled at B, $AB = 5cm, \angle ACB = 30°$.Find the length of BC and AC.

Question 24:

$$\frac{\tan\theta}{1-\cot\theta} = \frac{\cot\theta}{1-\tan\theta} = 1 + \tan\theta + \cot\theta$$

Question 25:

$$\frac{1-\sin\theta}{1+\sin\theta} - (\sec\theta - \tan\theta)^2$$

Question 26:

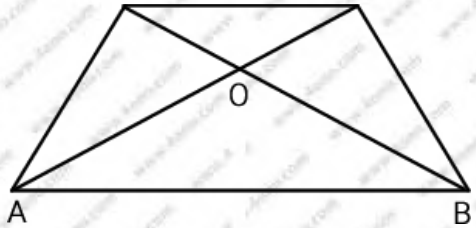

The diagonals of a trapezium ABCD with AB||DC intersect each other at point O. If AB = 2CD, find the ratio of the areas of triangles AOB and COD

Download More @www.4ono.com

4ono.com 4ono.com 4ono.com 4ono.com 4ono.com 4ono.com 4ono.com 4ono.com 4ono.com 4ono.com 4ono.com 4ono.com 4ono.com

Question 27. The table below gives the percentage distribution of female teachers in primary schools of rural areas of various states and union territories (U.T.) of India. Find the mean percentage of female teachers by using step-deviation method.

Percentage of female teachers	15-25	25-35	35-45	45-55	55-65	65-75	75-85
No. of states/ U.T.	6	11	7	4	4	2	1

OR

Classes	0-2	2-4	4-6	6-8	8-10	10-12	12-14
Frequency	1	2	1	P	6	2	3

Question 28. The following distribution shows the number of runs scored by some top batsman of the world in one-day cricket matches:

Runs-scored	Number of batsman
3000-4000	4
4000-5000	18
5000-6000	9
6000-7000	7
7000-8000	6
8000-9000	3
9000-10000	1
10000-11000	1

Find the mode

Q.29 Find the zeroes of the polynomial $f(x) = x^3 - 5x^2 - 16x + 80$, ***if its two zeroes are equal in magnitude but opposite in sign.***

Question 30:

Prove that the ratio of the areas of two similar triangles is equal to the square of the ratio of their corresponding sides.

Download More @www.4ono.com

4ono.com 4ono.com 4ono.com 4ono.com 4ono.com 4ono.com 4ono.com 4ono.com 4ono.com 4ono.com 4ono.com 4ono.com 4ono.com

Or

Prove that in a right angle triangle, the square of the hypotenuse is equal to the sum of squares of the other two sides.

Question 31:

Prove that:

$$tan^2A - tan^2B = \frac{cos^2B - cos^2A}{cos^2B\ cos^2A} = \frac{sin^2A - sin^2B}{cos^2A\ cos^2B}$$

Question 33:

If A = B = 60°. *Verify*

$(i)\ \cos(A-B) = \cos A \cos B + \sin A \sin B$
$(ii)\ \sin(A-B) = \sin A \cos B + \cos A \sin B$
$(iii)\ \tan(A-B) = \dfrac{\tan A - \tan B}{1 + \tan A \tan B}$

Question 34:

Prove that:

$$(cosec\ A - sin\ A)(secA - cos\ A) = \frac{1}{tan\ A + cot\ A}$$

Click Button Below To Buy Solution

BUY NOW WITH PayUmoney

Only ₹ 25

OR

Call us on ***9557655662*** for *Paytm* or *UPI / NEFT payment*

Download More @www.4ono.com

4ono.com 4ono.com 4ono.com 4ono.com 4ono.com 4ono.com 4ono.com 4ono.com 4ono.com 4ono.com 4ono.com 4ono.com 4ono.com

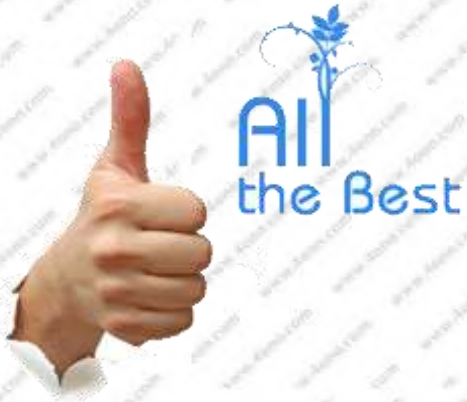

Download More @www.4ono.com